Name_____

Measuring MyPyramid for Kids

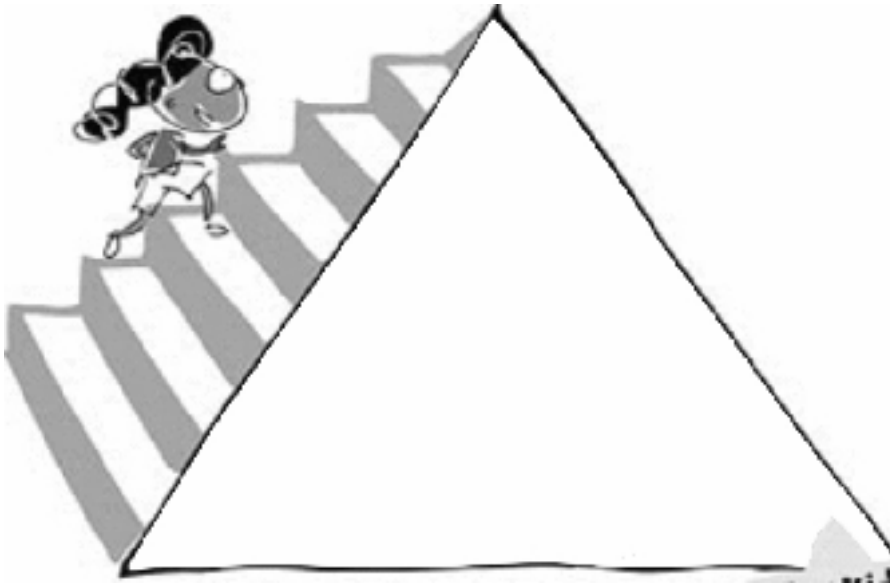

How many inches are the lines on each side of the triangle?

How many inches is the line at the bottom of the triangle?

What is the length of the longest step at the bottom?

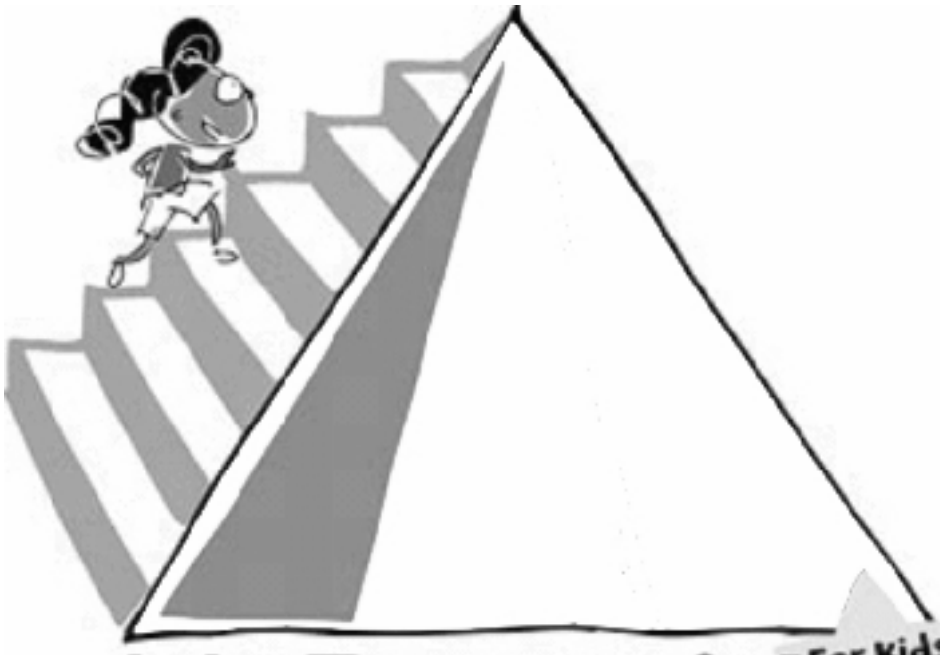

How long is the bottom of the smaller triangle?

How long is the longest side of the smaller triangle?

What group is the orange triangle in MyPyramid?

Name: Answer Key

Measuring MyPyramid for Kids

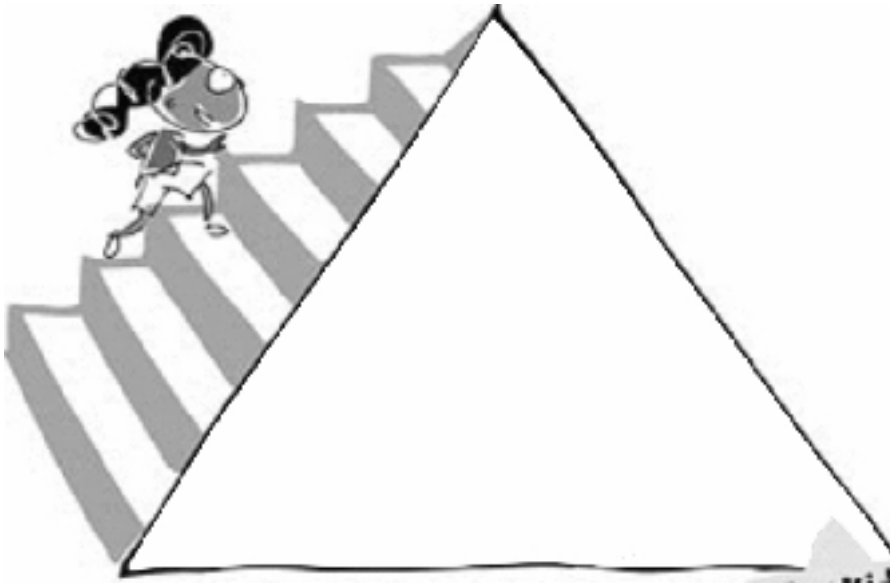

How many inches are the lines on each side of the triangle?

3½ inches

How many inches is the line at the bottom of the triangle?

4 inches

What is the length of the longest step at the bottom?

1½ inches

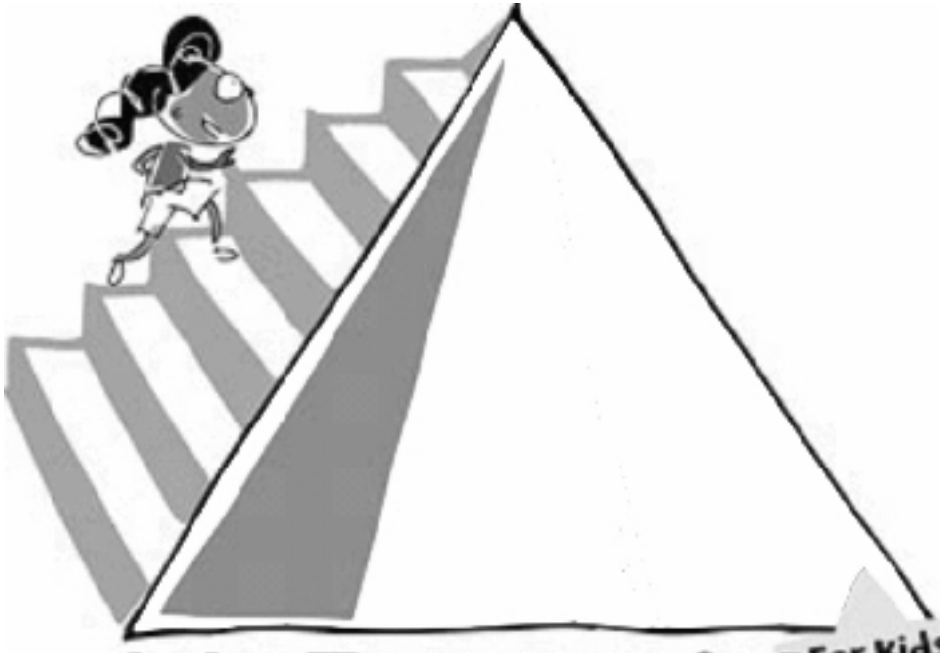

How long is the bottom of the smaller triangle?

1 inch

How long is the longest side of the smaller triangle?

3⅜ inches

What group is the orange triangle in MyPyramid?

Grain